Ábaco Soroban

REPRESENTACIÓN DE NÚMEROS III

Imagina estas cantidades y sitúa las cuentas en los ábacos.

3.002

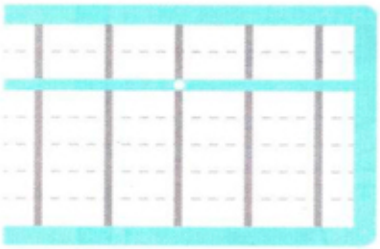

45.300

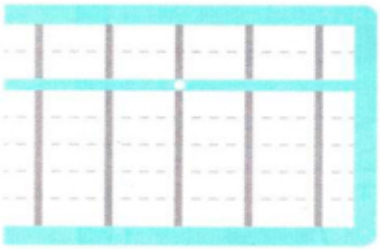

1.477

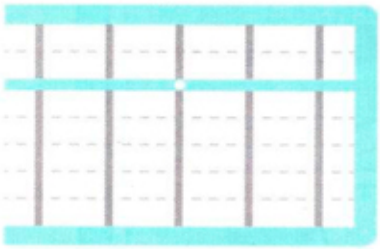

941

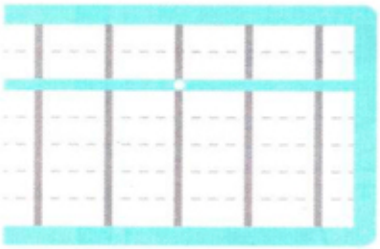

7.923

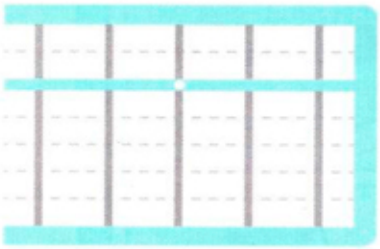

1.461

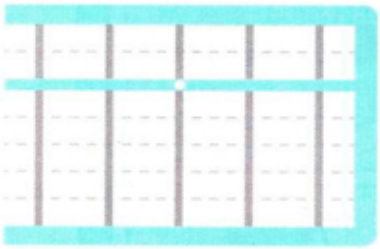

16.412

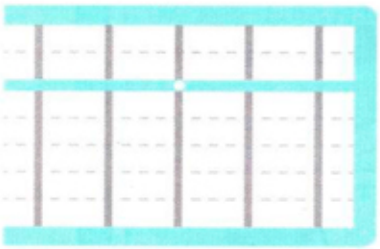

63.396

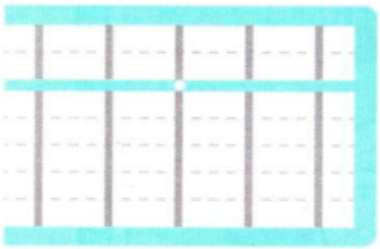

10.010

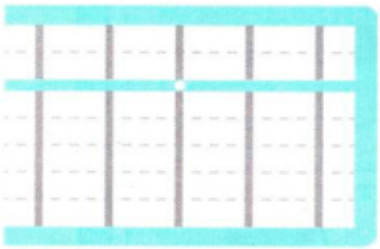

72.038

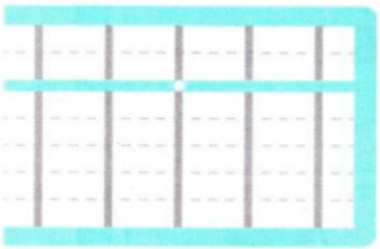

80.090

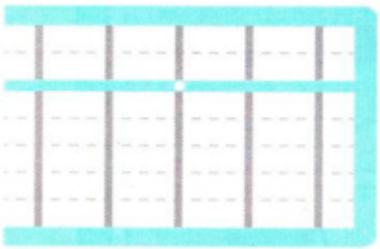

29.104

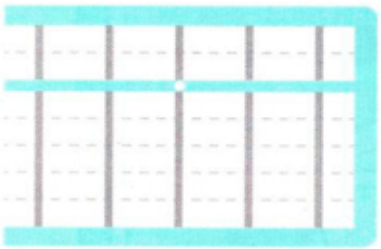